MATH 162 GW V 3 FEBRUARY 2016

Problem 1

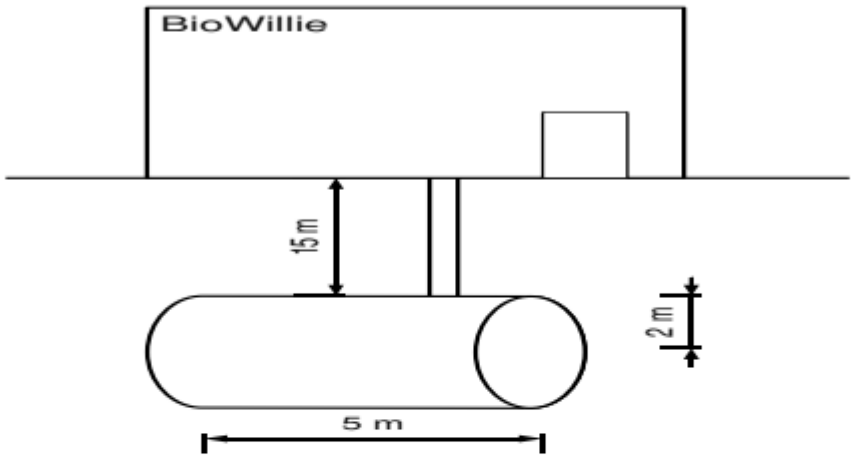

[12 points] Country music legend Willie Nelson is concerned about our dependence of fossil fuels. In 2005, he started a company which sells a bio-diesel fuel called BioWillie. He recently added a new cylindrical underground storage tank at his factory, and he needs to know how much work is required to pump all the fuel in a full tank to the surface. The tank is pictured below. It is 5 meters long and has a radius of 2 meters. Its center line is 17 meters underground. BioWillie fuel has a density of 900 kg per cubic meter. Make sure to include appropriate units and justification to support your answers.

a. [7 points] Write an expression that approximates the work done in lifting a horizontal slice of fuel that is h_i meters below the ground's surface, given that the thickness of the slice is Δh meters.

b. [5 points] Help Willie Nelson by computing the work required to pump all the fuel in a full tank to the ground's surface. You can use your calculator to compute your final answer.

Problem 2

Recall the quiz 2 problem. Now compute the work done in digging the hole.

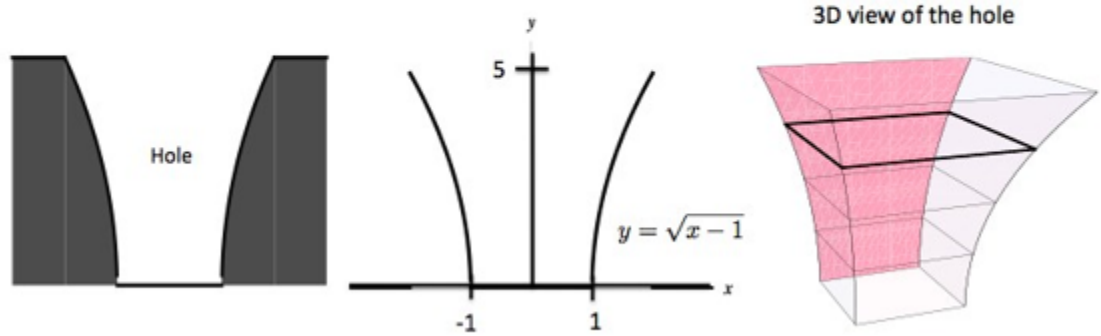

[10 points] As part of an exploration assignment, a team of mining engineers dug a hole in the ground. The hole takes the shape of a solid region of known cross-section. The hole is narrow at its bottom and becomes wider as the height rises toward ground level. The base region, which stands vertically, is pictured below. Cross-sections taken perpendicular to the y-axis are squares with one side lying on the xy-plane.

The variables x and y are given in meters.

The density of the soil is 1600 kg

Problem 3

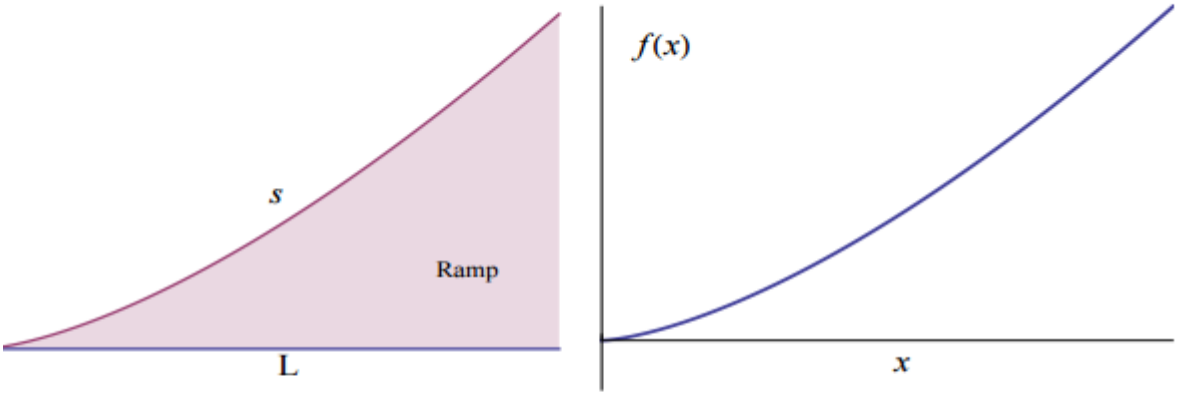

[8 points] A company wants to design a bicycle ramp using the shape of the graph of the function $f(x) = \frac{4}{3}x^{\frac{3}{2}}$,where x is the length in meters of the base of the ramp.

Find the length s of a ramp with base of length L. Show all your work.

Problem 4

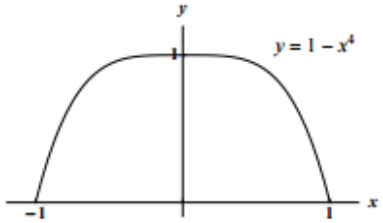

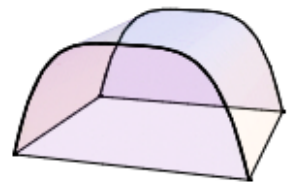

[11 points] The lateral faces of a tank are determined by the curve $y = 1 - x^4$ and the x-axis (where x and y are measured in meters). The length of the tank is 10 meters. Be sure to include units in your answers.

a. [5 points] The tank is filled with water to a height of one half a meter. If the density of water is $1,000$ kg/m^3, write an expression that approximates the mass of one slice of water y meters above the ground and Δy meters thick.

b. [2 points] Write a definite integral that represents the total mass of water in the tank.

c. [4 points] Write a definite integral that represents the amount of work required to pump the water to the top of the tank.